ALL SAINTS PUBLIC SCHOOL YEARLY EXAMINATION-2024

LEVEL 1- Numeracy

Total marks 50

Name of student:

Class: LKG

1. Fill in the missing numbers (10 mark)

1		3			6				
11								19	20
21						27		29	
31		33			36		38		
41		43	44				48		50

2. Count and write (10 mark)

a.

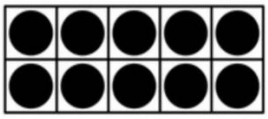

b.

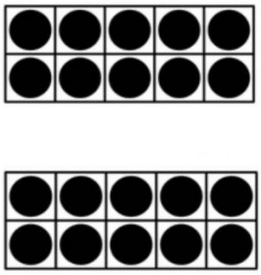

3. What comes between 20 and 22 ? (5 mark)

20, ☐ ,22

4. What comes before 30? (5 mark)

☐ ,30

5.

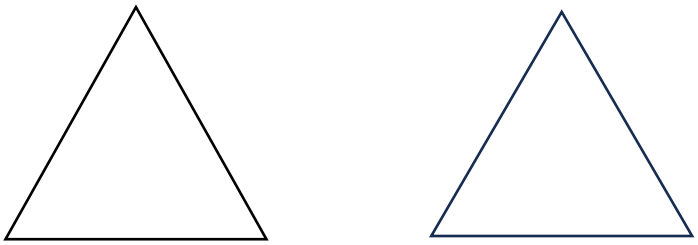

Do as per instruction ,starting from the left.

- Tick the first triangle with a blue crayon
- Tick the second triangle with a red crayon

(10 mark)

6. Tick the below items which is one more than 7?

(10 mark)

a. 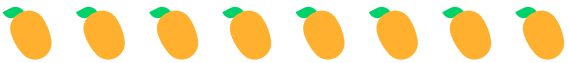

b. 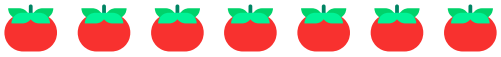

c. 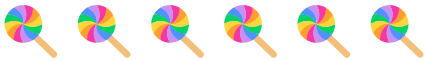

d. 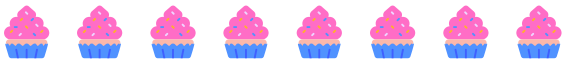